MAE 3 Extra Credit Assignment

The following sketching assignment is for Extra Credit.
Instructions: In the accompanying box draw the ISOMETRIC view of the objects below such that it exactly generates the given views. There are no hidden lines within the objects.

Brain Teaser 1:

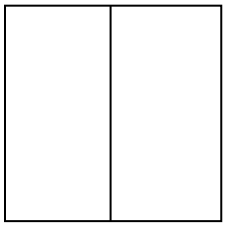

Top View

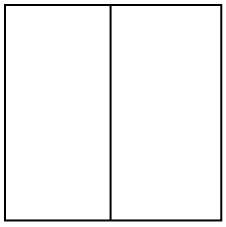

Front View

Isometric View

Brain Teaser 2:

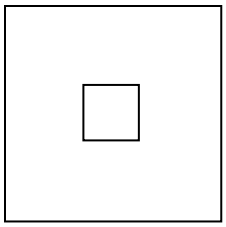

Top View

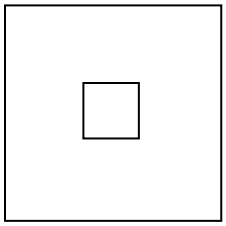

Front View

Isometric View